Maths Assignment

Class-2

Chapter: Division

Q1.

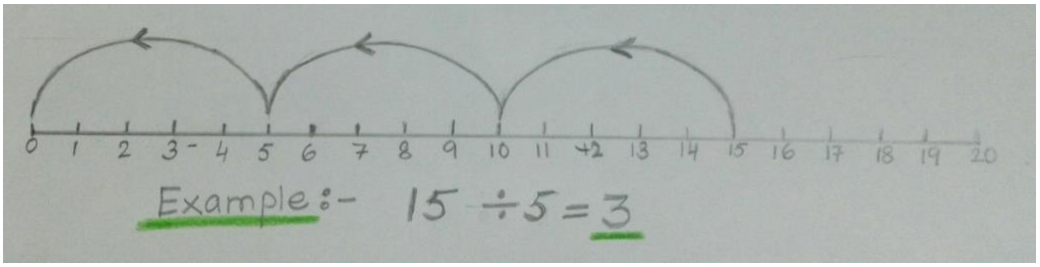

Division on the number line.

(a)

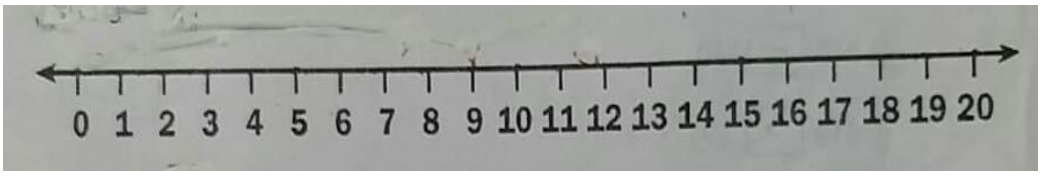

20 ÷ 4 =

(b)

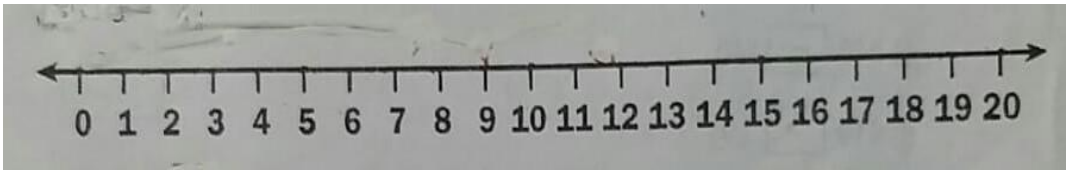

14 ÷ 7 =

(c)

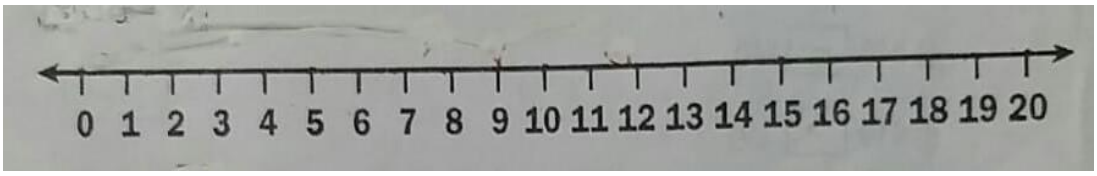

16 ÷ 4 =

Q2. Do Worksheet no.2 in your Maths workbook. Number line do it in your Maths copy.